Task sheet 1.1

The main bones of the human body

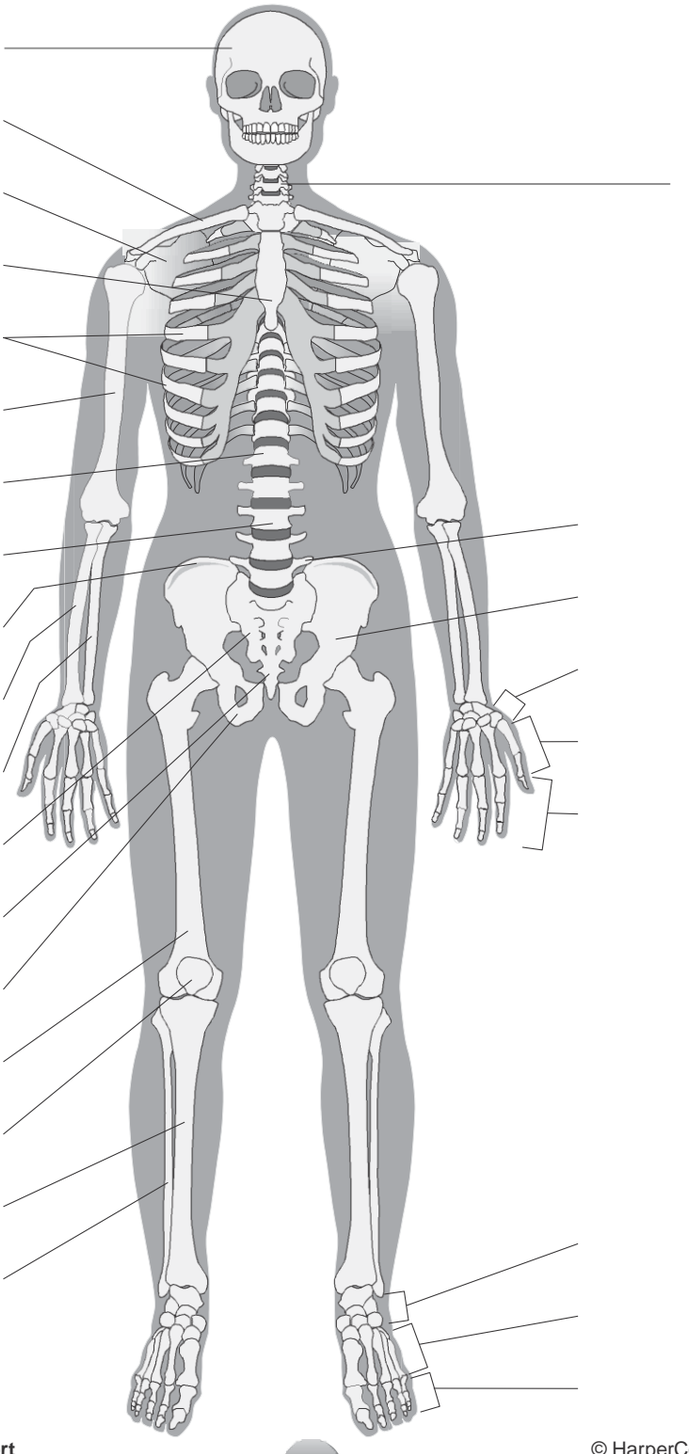

P1 Describe the structure and function of the skeletal system

Label the diagram with the main bones of the body.

© HarperCollins Publishers Ltd 2011

18466_P001_018.indd 11 15/06/2011 11:42

Task sheet 1.2

The joints of the human body

P2 Describe the different classifications of joints

Label the diagrams with the name of the joint, the type and the range of movement which can occur at each.

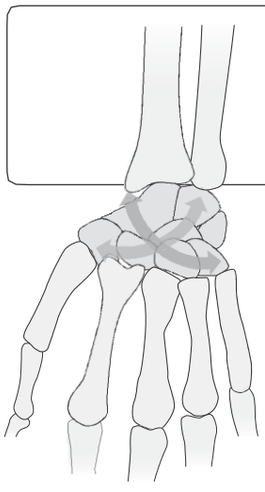

This is the ..... joint which is an example of a ..... joint. The movement that occurs at this particular joint is ..... .

This is the ..... joint which is an example of a ..... joint. The movement that occurs at this particular joint is ..... .

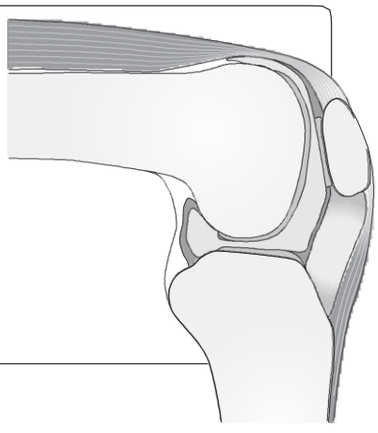

This is the ..... joint which is an example of a ..... joint. The movement that occurs at this particular joint is ..... .

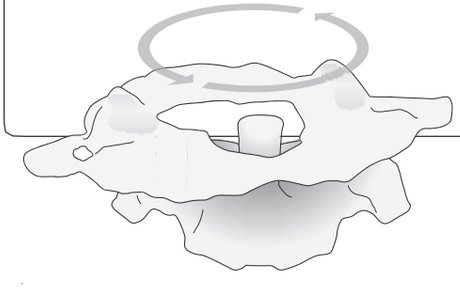

This is the ..... joint which is an example of a ..... joint. The movement that occurs at this particular joint is ..... .

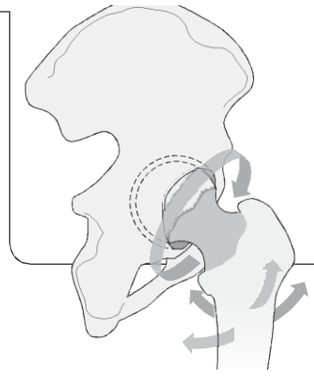

This is the ..... joint which is an example of a ..... joint. The movement that occurs at this particular joint is ..... .

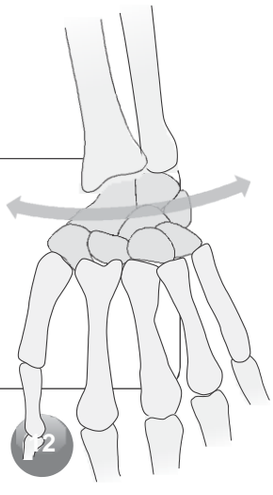

© HarperCollins Publishers Ltd 2011

18466_P001_018.indd 12 15/06/2011 11:42

Task sheet 1.3

The major muscles of the human body

P3 Identify the location of the major muscles in the human body

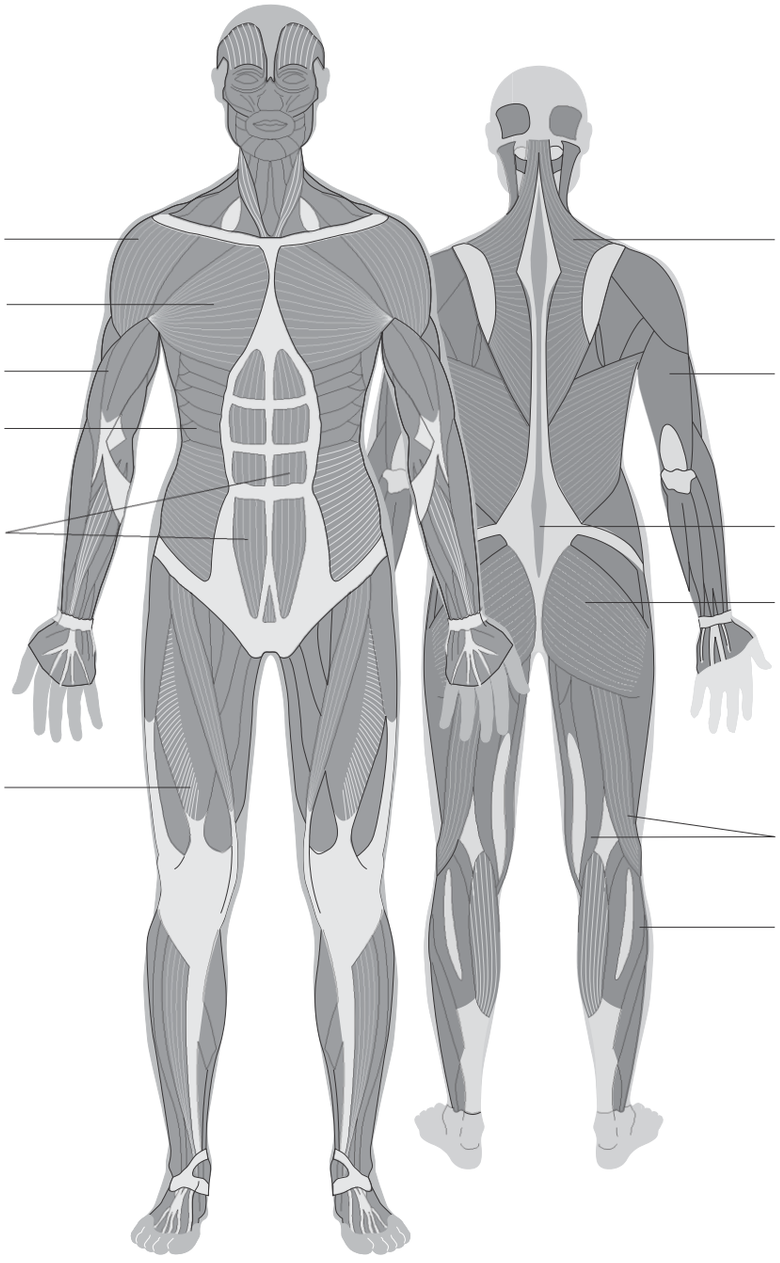

Label the major muscles of the human body.

© HarperCollins Publishers Ltd 2011

18466_P001_018.indd 13 15/06/2011 11:42

Task sheet 1.4

The action of a muscle movement

P4 Describe the function of the muscular system and the different types of fibres
M1 Explain the function of the muscular system and the different types of fibre

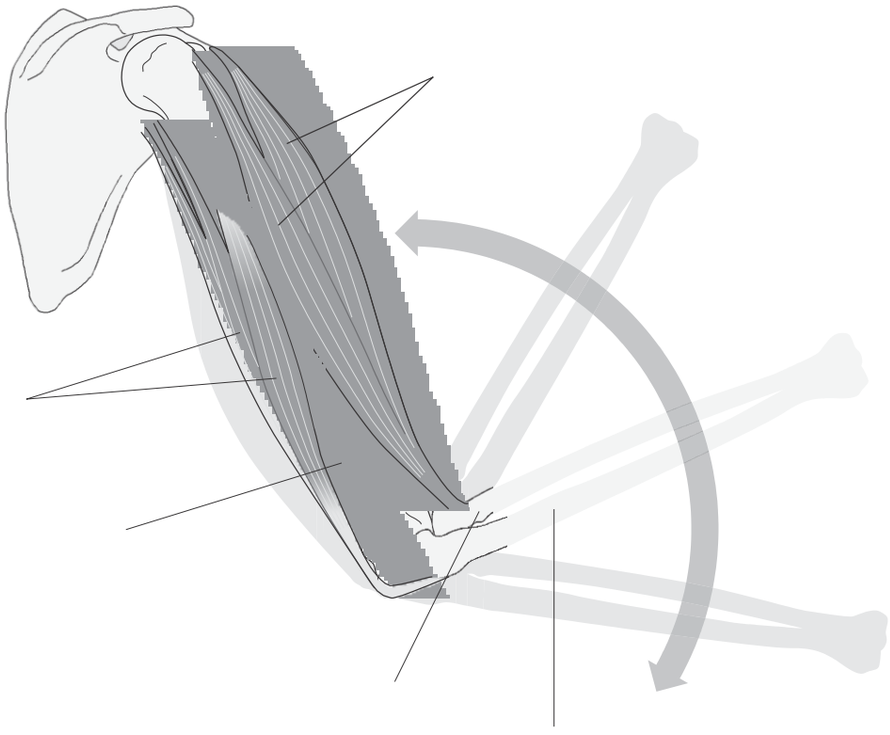

Label the diagram of the arm with bones and muscles that are shown.

For the movement of flexion which is shown in the diagram, identify the following muscles:

- the antagonist in the flexion movement .....
- the agonist in the flexion movement .....

What is meant by the following two terms?

- synergist .....
- fixator .....

© HarperCollins Publishers Ltd 2011

18466_P001_018.indd 14 15/06/2011 11:42

Task sheet 1.5

The heart

P5 Describe the structure and function of the cardiovascular system

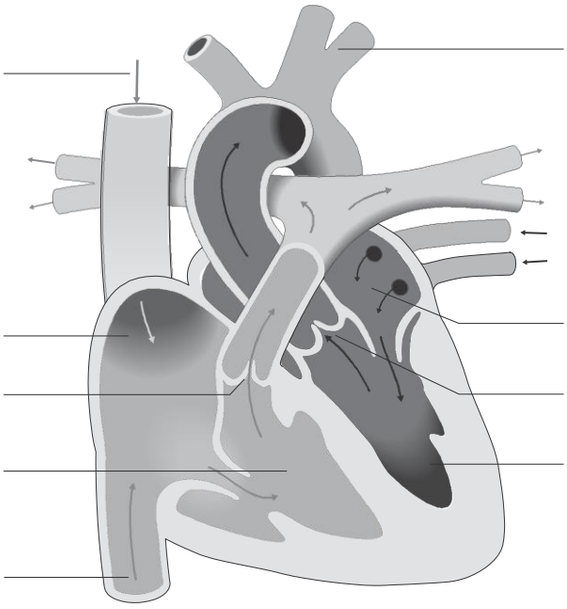

Label the diagram of the heart.

Briefly describe the following blood vessels:

- arteries

- arterioles

- capillaries

- veins

- venuoles

© HarperCollins Publishers Ltd 2011

18466_P001_018.indd 15 15/06/2011 11:42

Task sheet 1.6

The respiratory system

P6 Describe the structure and function of the respiratory system

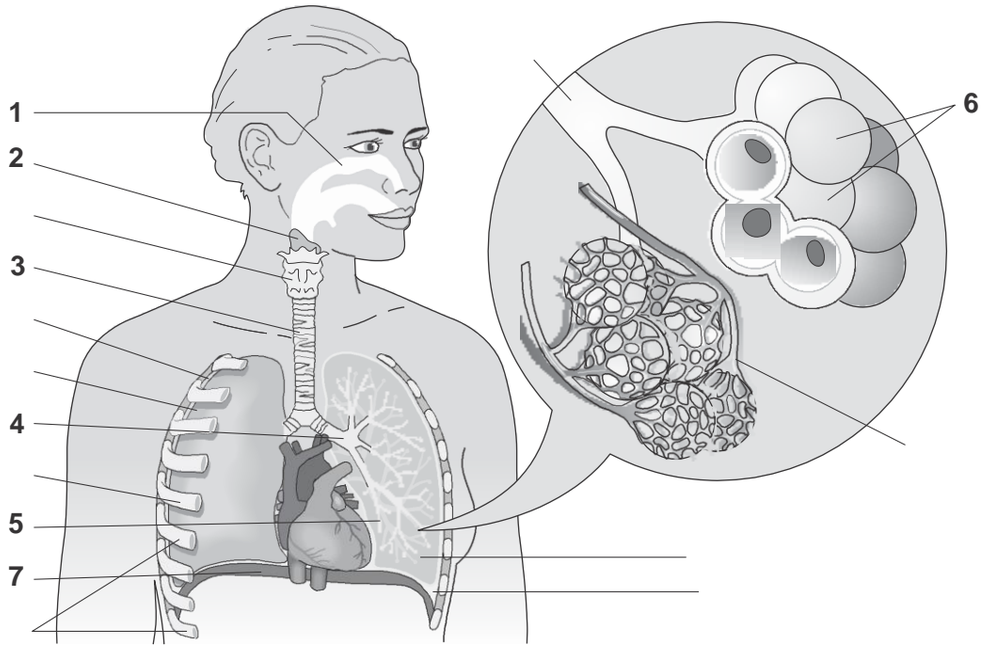

Label the diagram of the respiratory system.

Briefly describe the seven parts of the respiratory system which are labelled above:

1. .....

.....

2. .....

.....

3. .....

.....

4. .....

.....

5. .....

.....

6. .....

.....

7. .....

© HarperCollins Publishers Ltd 2011

18466_P001_018.indd 16 15/06/2011 11:42

Task sheet 1.7

The mechanisms of breathing

P6 Describe the structure and function of the respiratory system

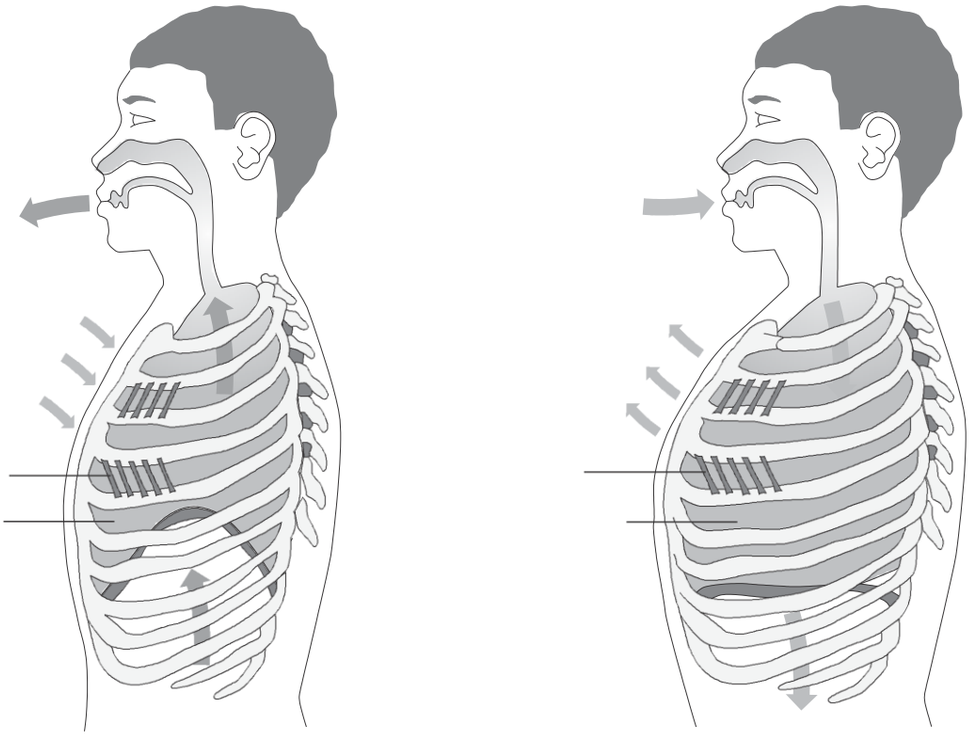

Label the diagram to show what happens during inhalation and exhalation.

Describe how the action of breathing in and out occurs through the movement of the intercostal muscles and the diaphragm.

© HarperCollins Publishers Ltd 2011

18466_P001_018.indd 17 15/06/2011 11:42

Task sheet 1.7 Continued

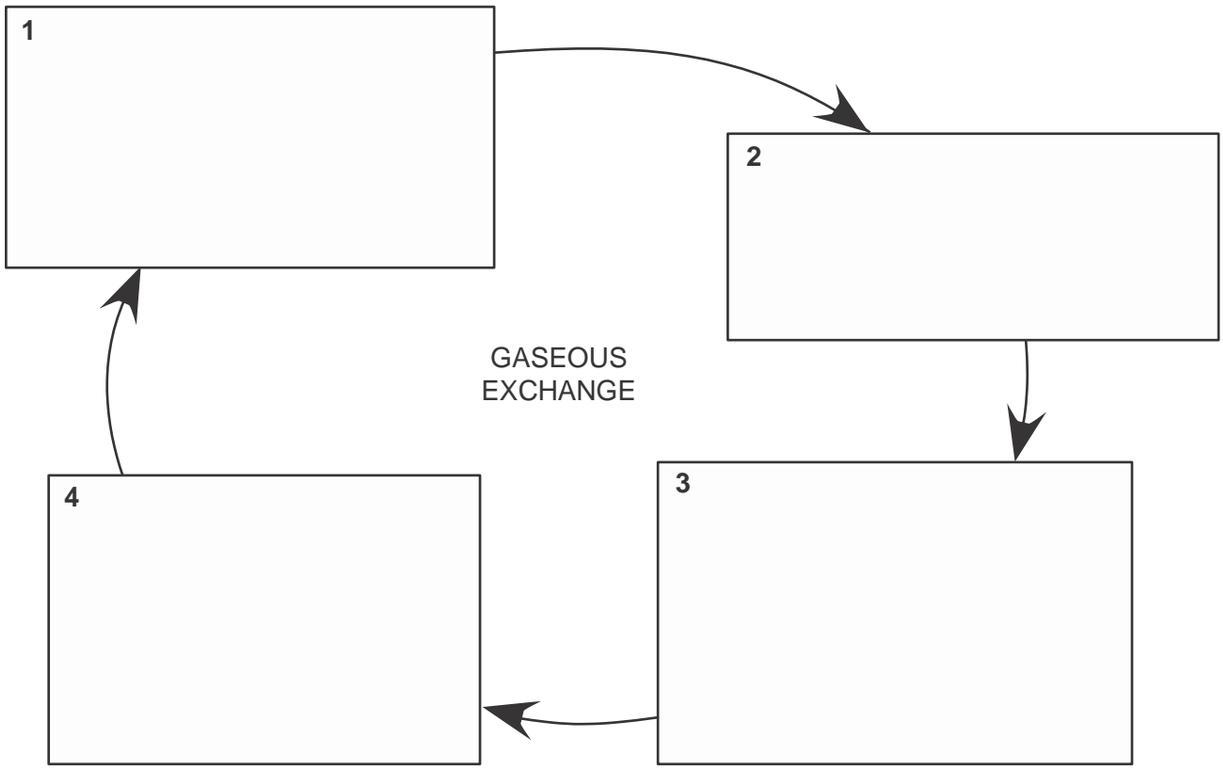

Describe the process of gaseous exchange shown in the diagram by adding your own words in boxes 1 to 4.

Define the terms listed below:

- respiratory volume .....
- vital capacity .....
- tidal volume .....
- inspiratory reserve volume .....
- expiratory reserve volume .....
- residual volume .....
- total lung capacity .....

© HarperCollins Publishers Ltd 2011

18466_P001_018.indd 18 15/06/2011 11:42